How Many You Can Count?

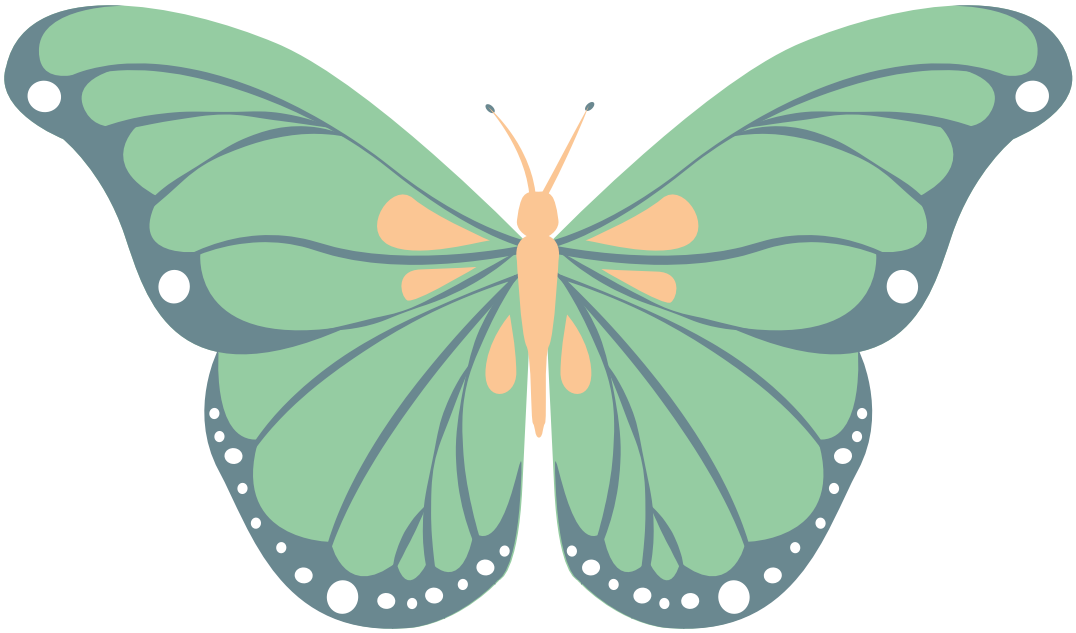

Count the image below & trace the right box

3	1	7

https://www.etsy.com/ca/shop/BAYGDigitals

How Many You Can Count?

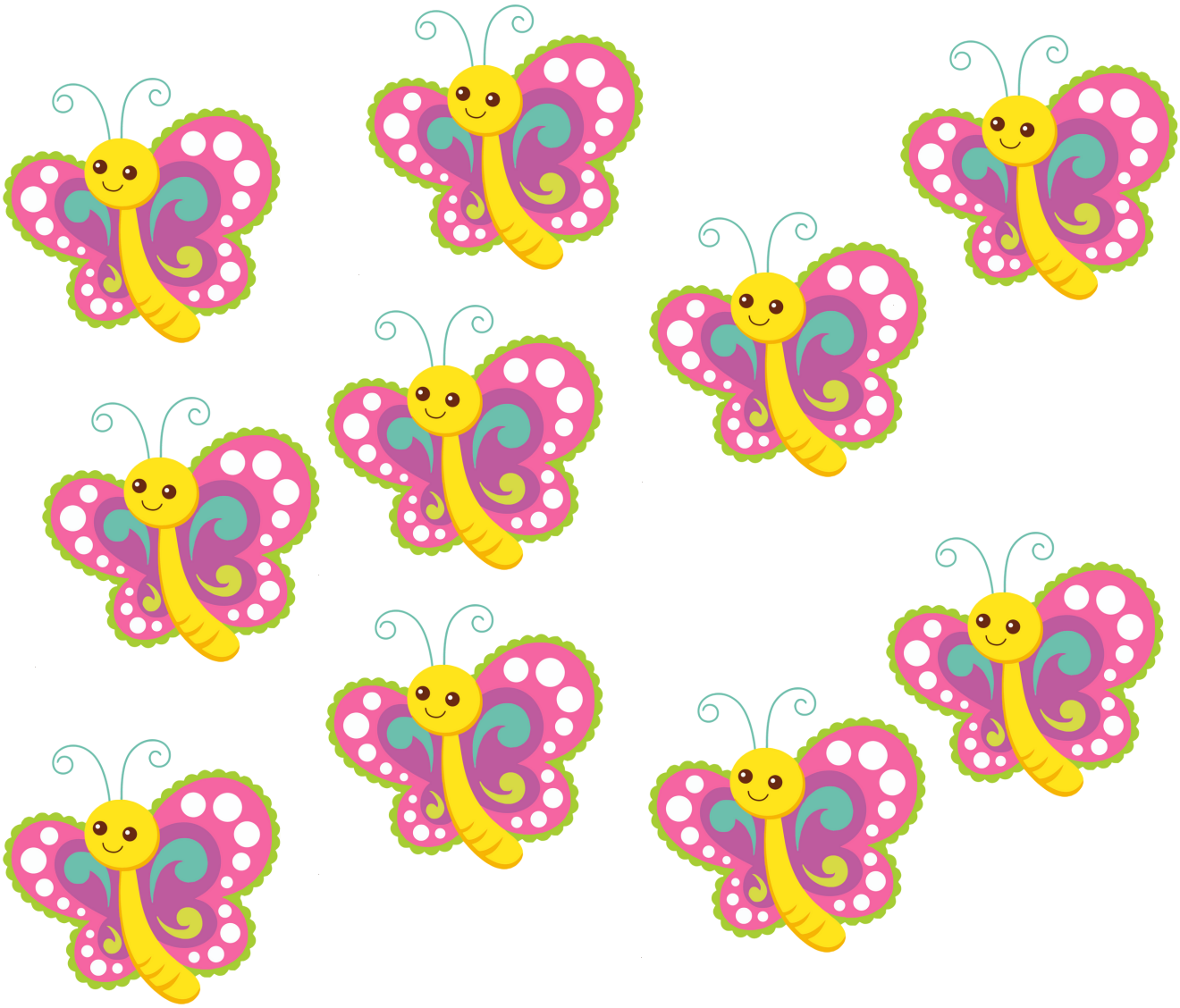

Count the image below & trace the right box

8	10	9

https://www.etsy.com/ca/shop/BAYGDigitals

How Many You Can Count?

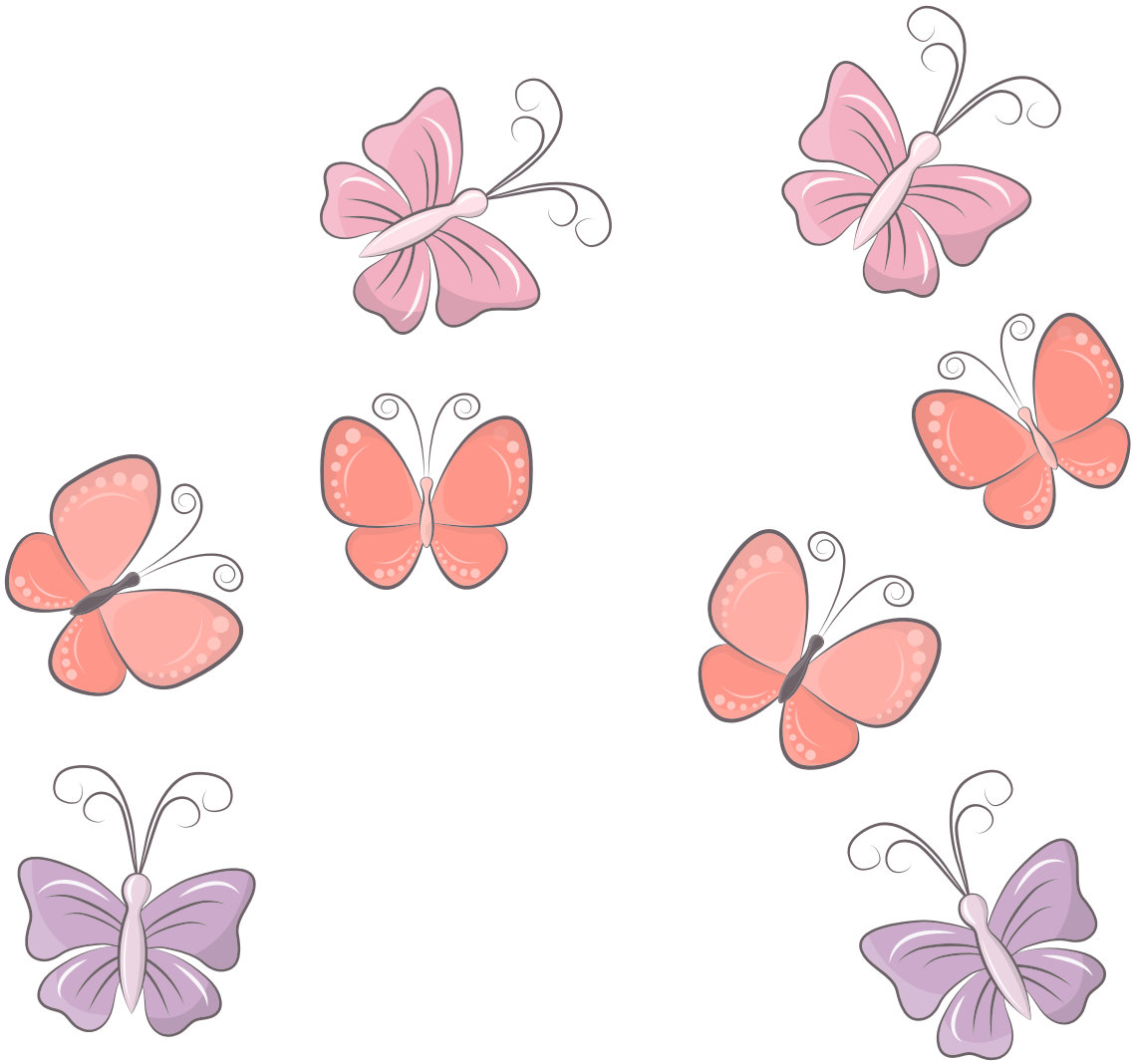

Count the image below & trace the right box

0	8	7

https://www.etsy.com/ca/shop/BAYGDigitals

How Many You Can Count?

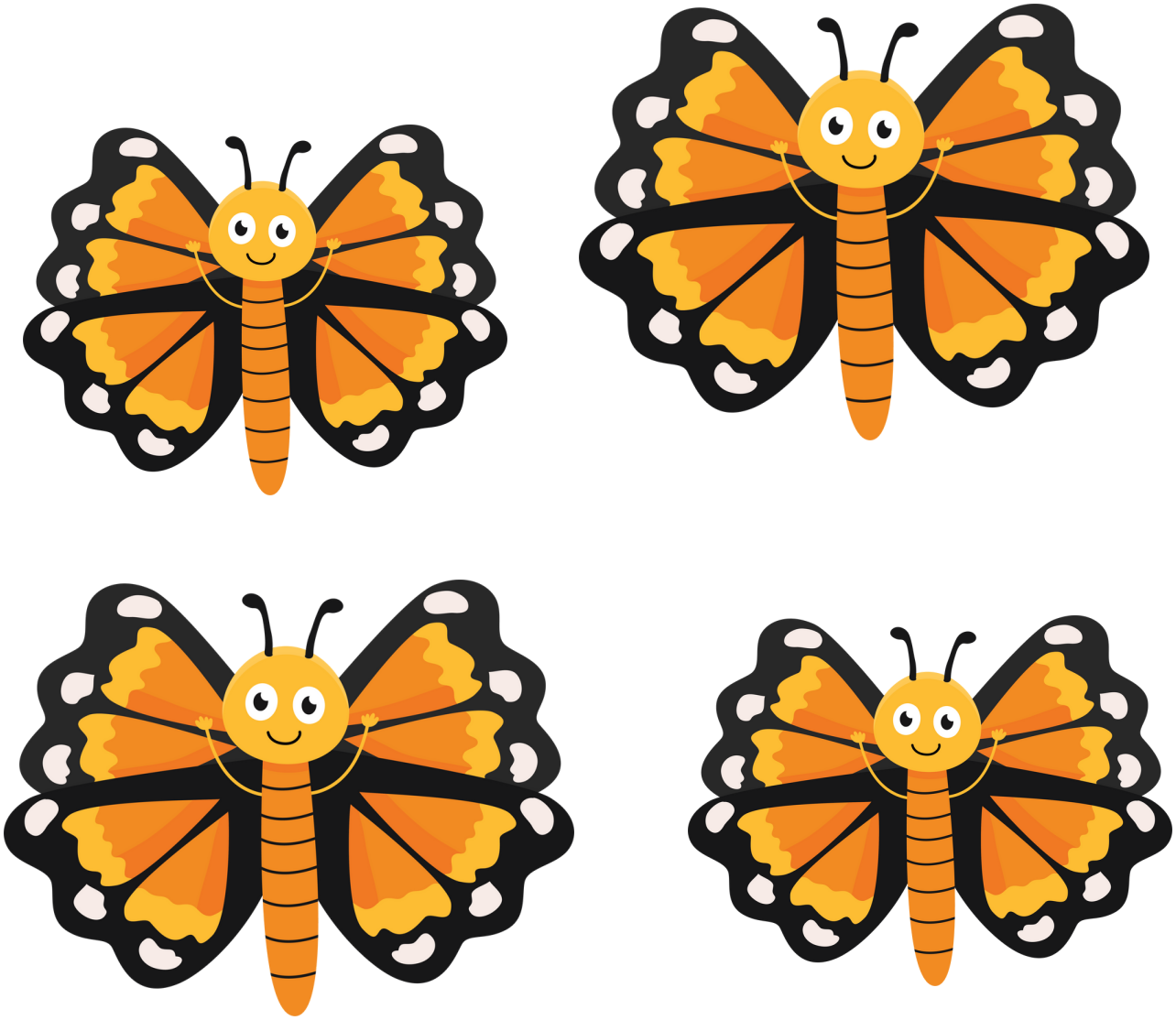

Count the image below & trace the right box

3	4	5

https://www.etsy.com/ca/shop/BAYGDigitals

How Many You Can Count?

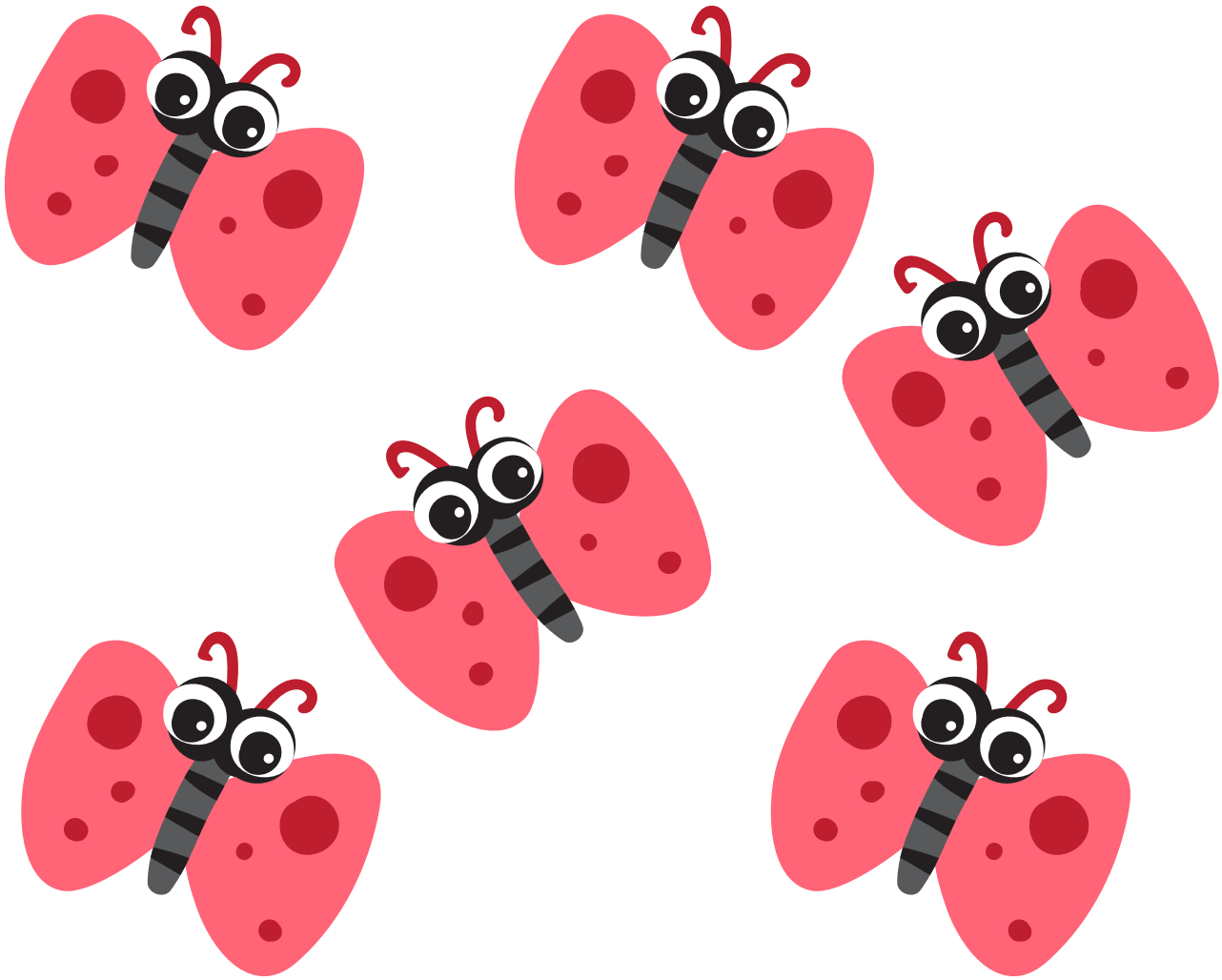

Count the image below & trace the right box

8	6	7

https://www.etsy.com/ca/shop/BAYGDigitals

How Many You Can Count?

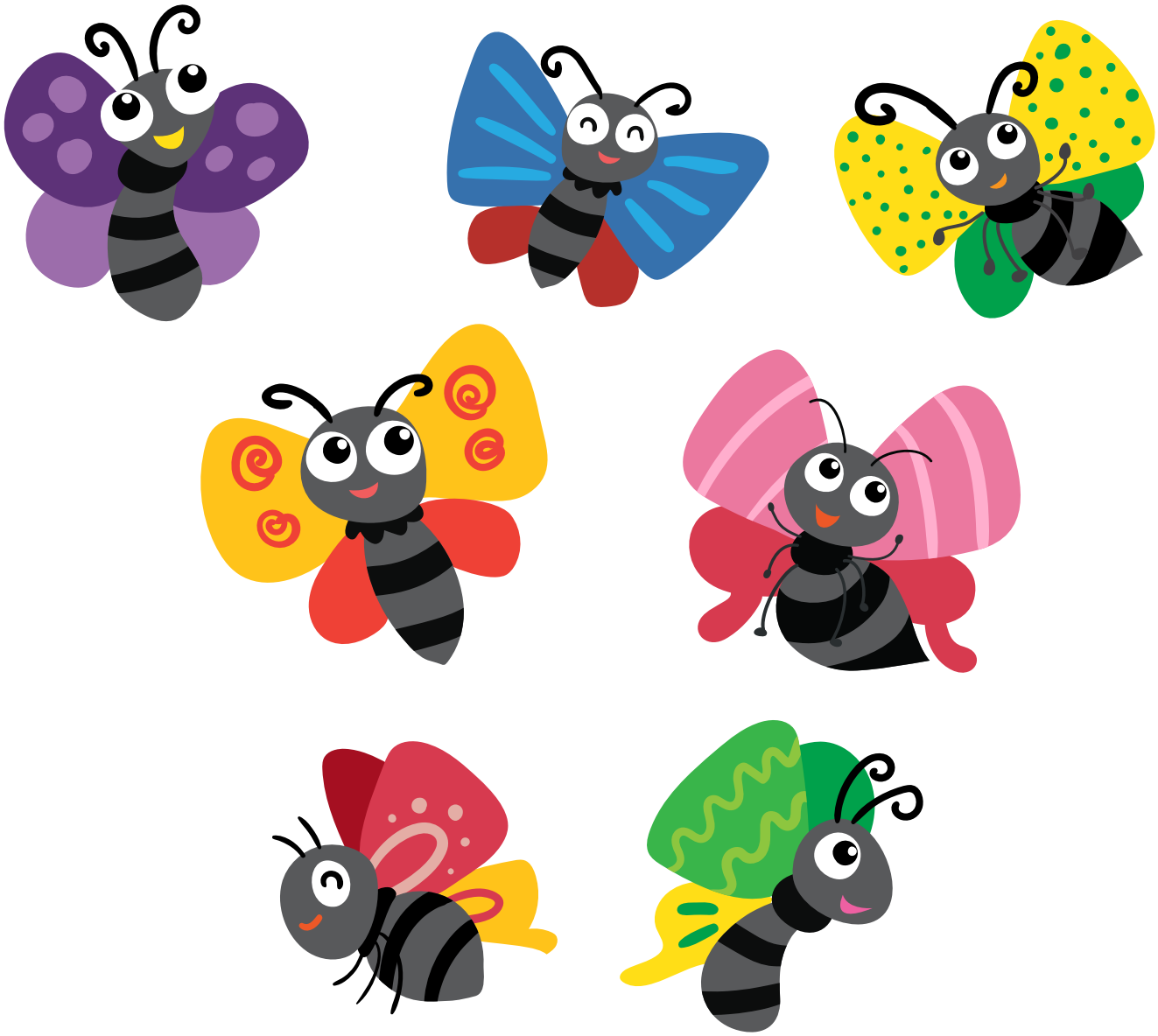

Count the image below & trace the right box

3	1	7

https://www.etsy.com/ca/shop/BAYGDigitals

How Many You Can Count?

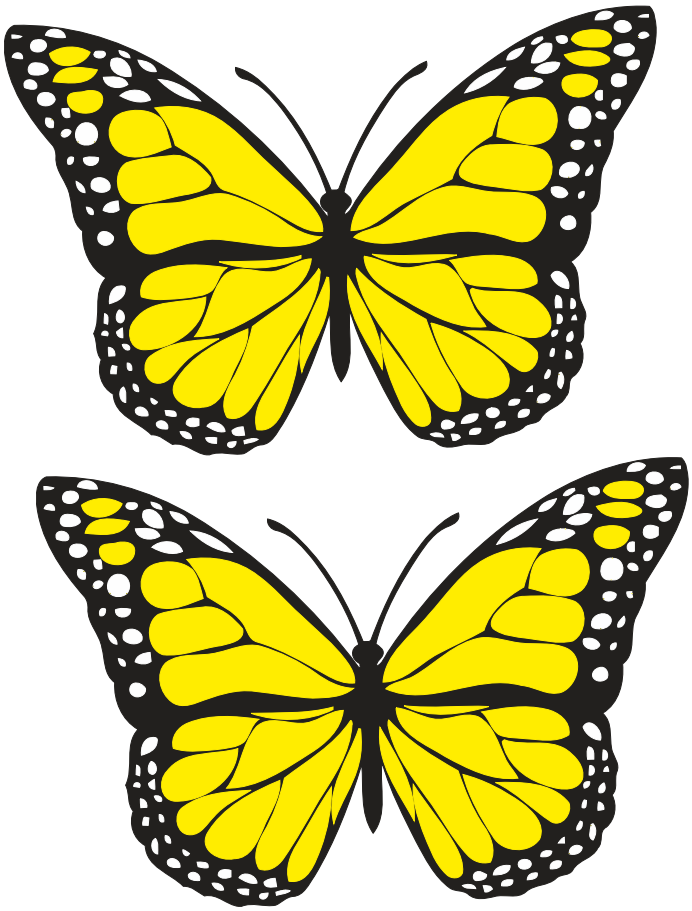

Count the image below & trace the right box

2	8	7

https://www.etsy.com/ca/shop/BAYGDigitals

How Many You Can Count?

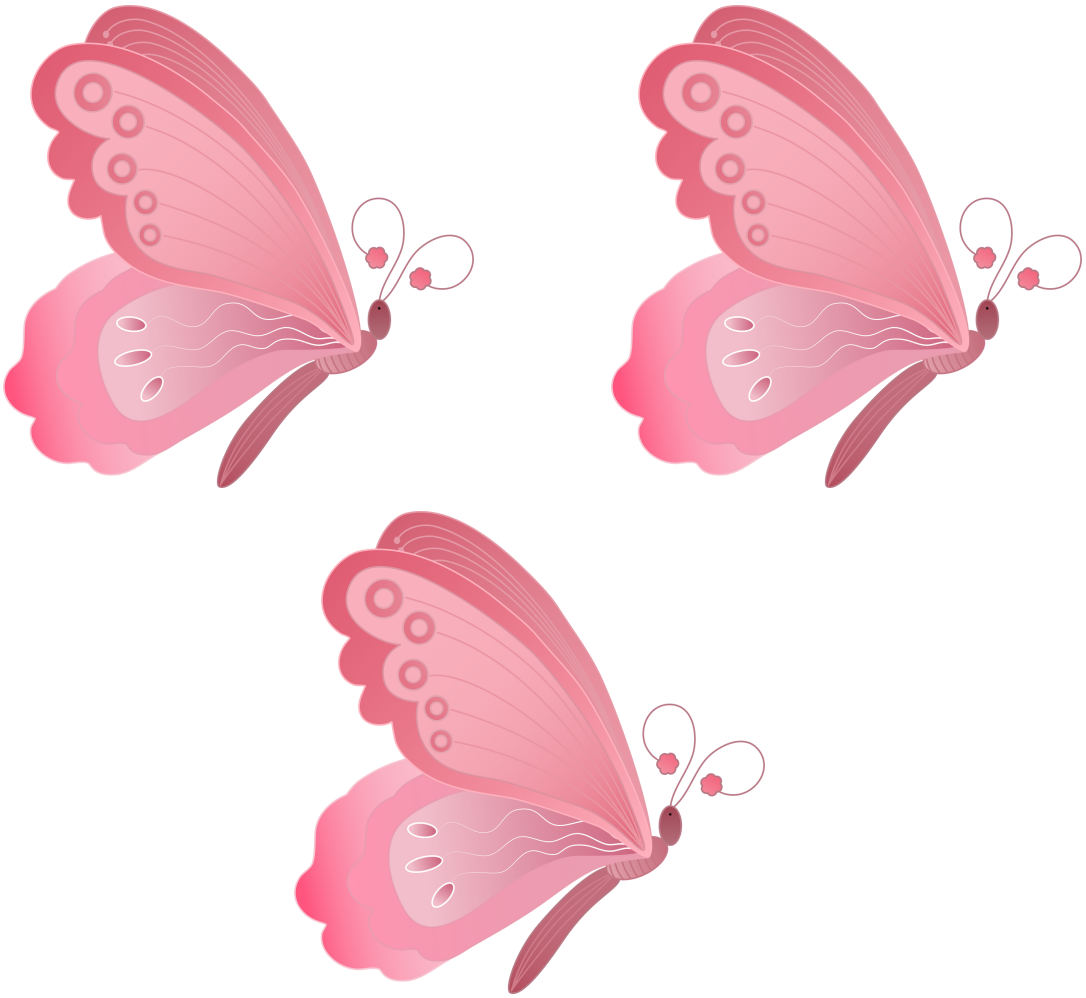

Count the image below & trace the right box

3	4	5

https://www.etsy.com/ca/shop/BAYGDigitals

How Many You Can Count?

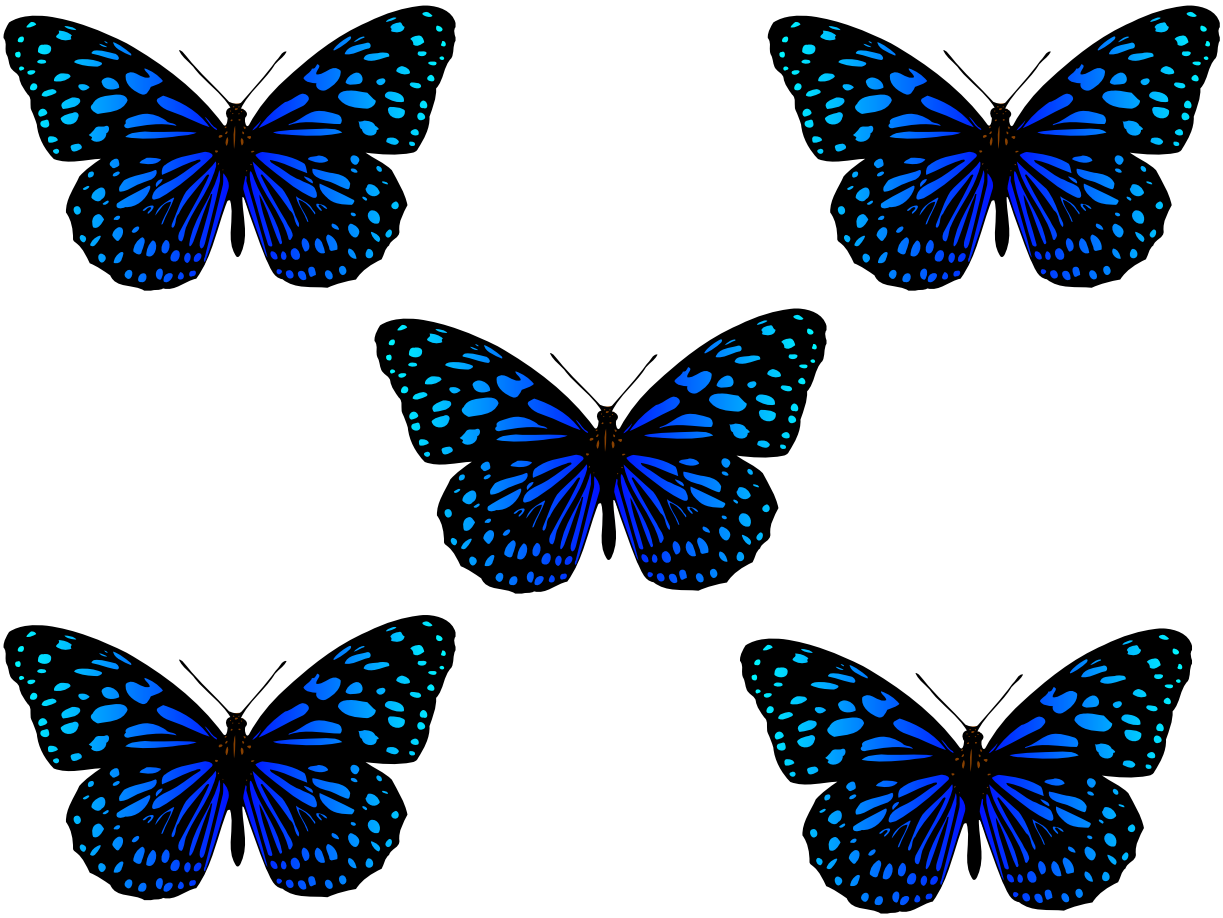

Count the image below & trace the right box

3	5	7

https://www.etsy.com/ca/shop/BAYGDigitals

How Many You Can Count?

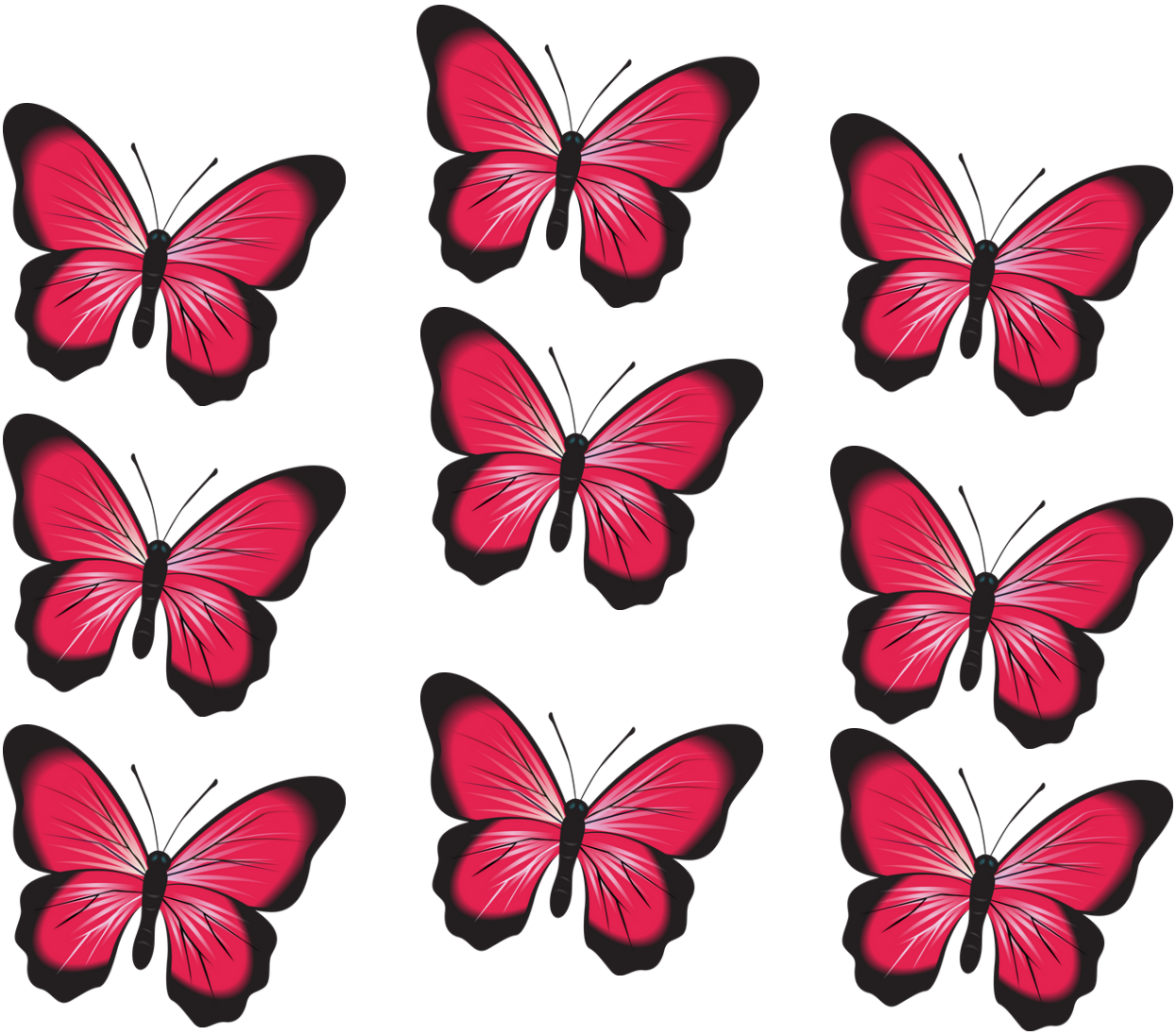

Count the image below & trace the right box

7	9	8

https://www.etsy.com/ca/shop/BAYGDigitals

How Many You Can Count?

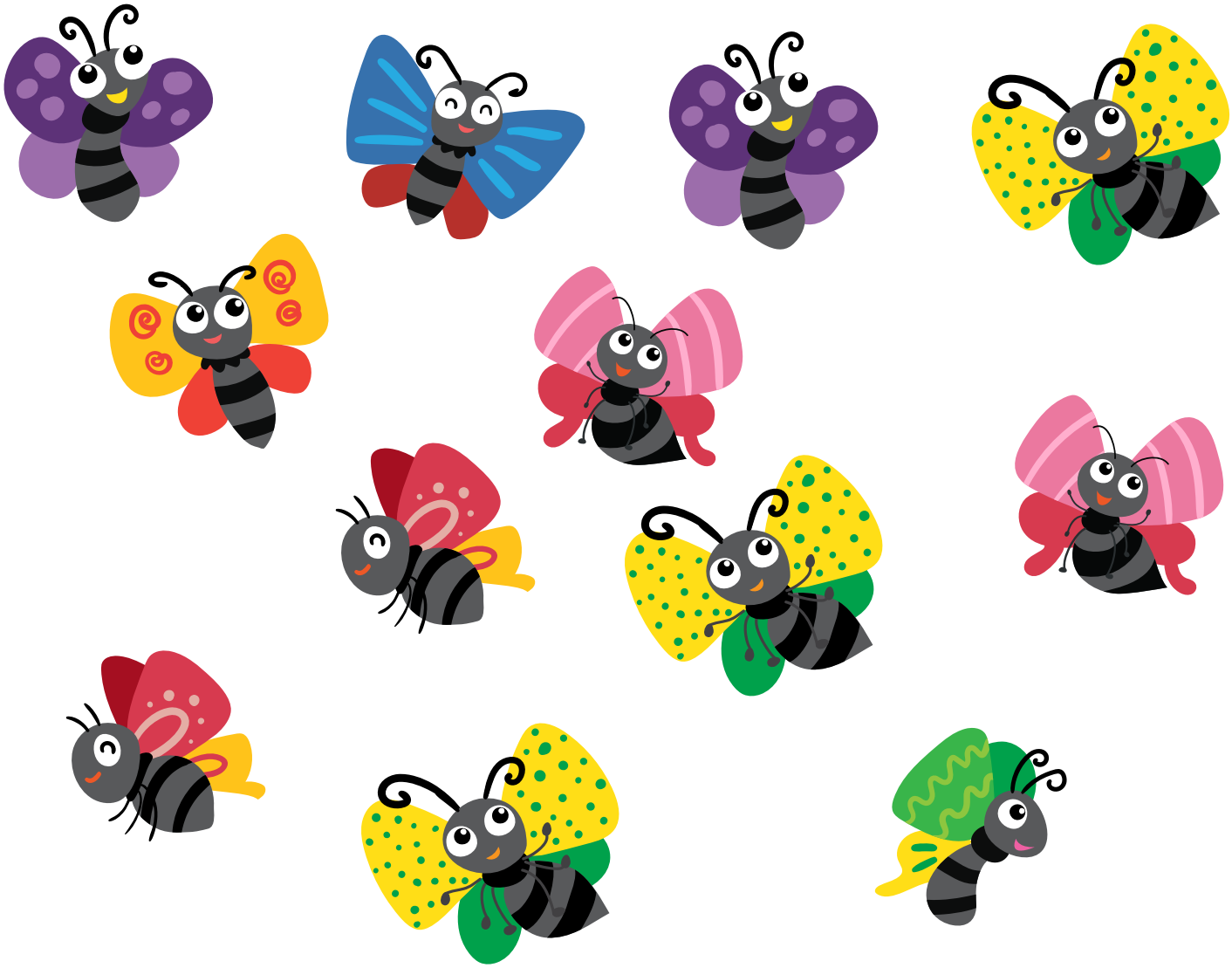

Count the image below & trace the right box

12	14	17

https://www.etsy.com/ca/shop/BAYGDigitals

How Many You Can Count?

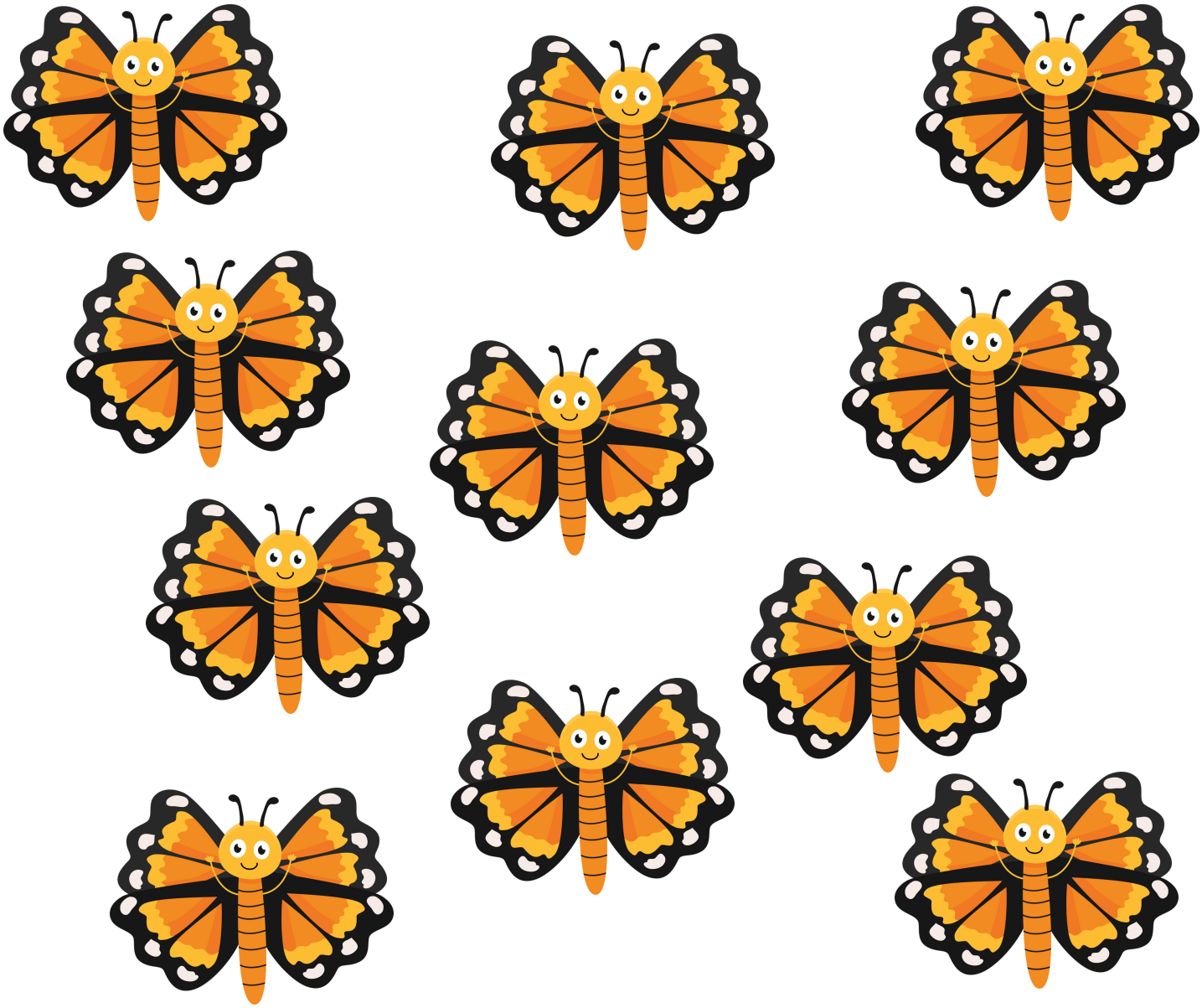

Count the image below & trace the right box

11	12	13

https://www.etsy.com/ca/shop/BAYGDigitals

How Many You Can Count?

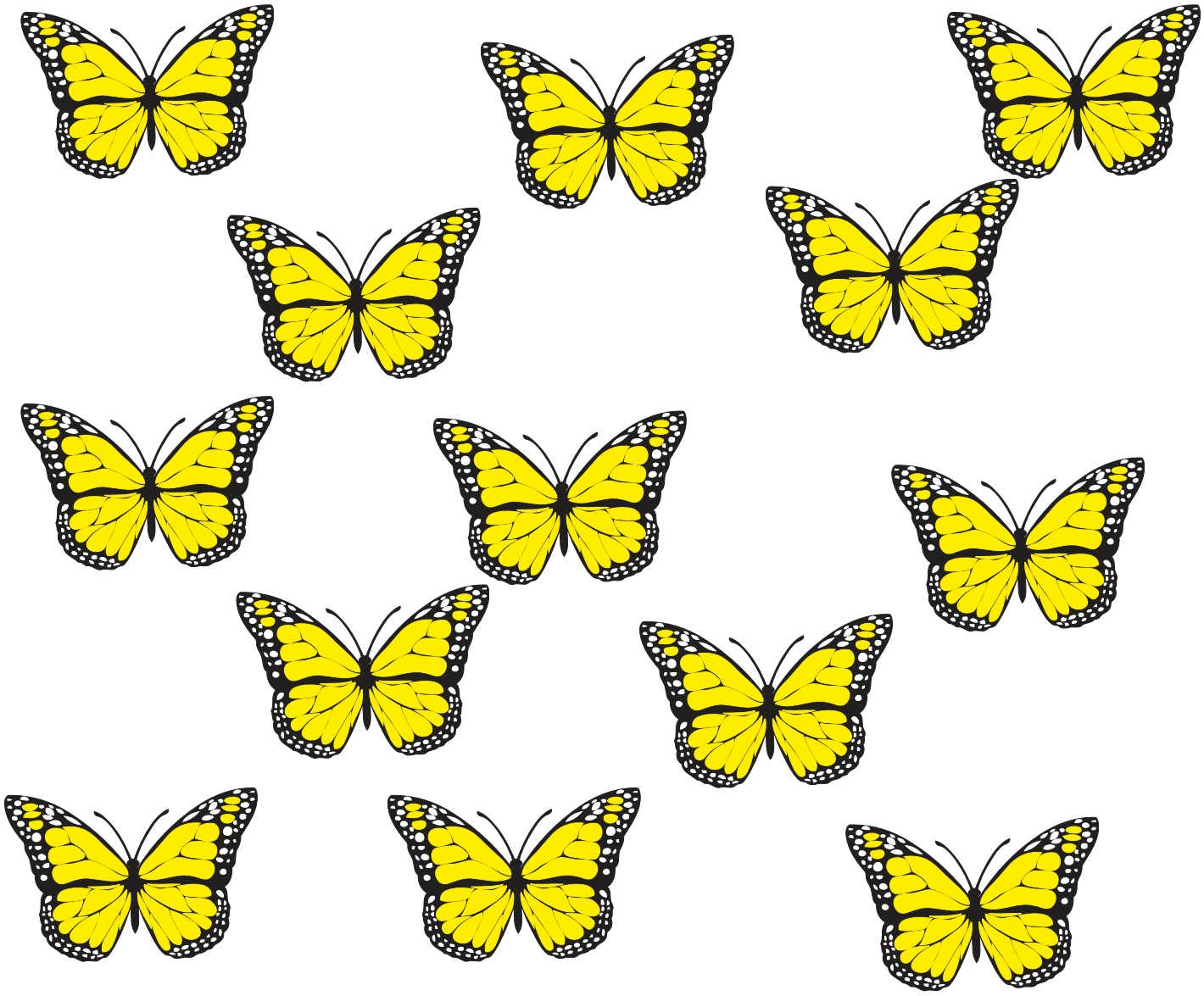

Count the image below & trace the right box

12	13	17

https://www.etsy.com/ca/shop/BAYGDigitals

How Many You Can Count?

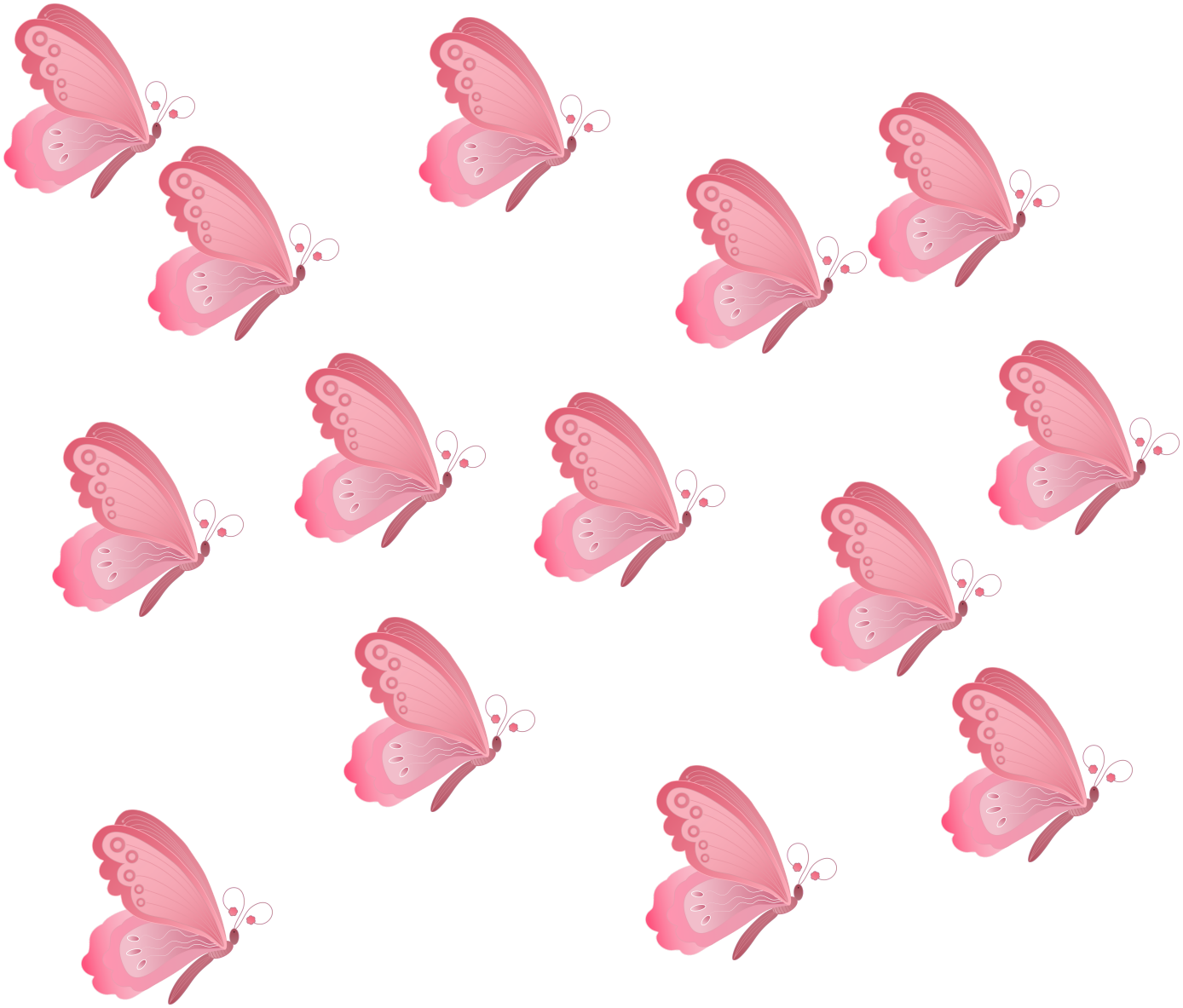

Count the image below & trace the right box

13	14	15

https://www.etsy.com/ca/shop/BAYGDigitals

How Many You Can Count?

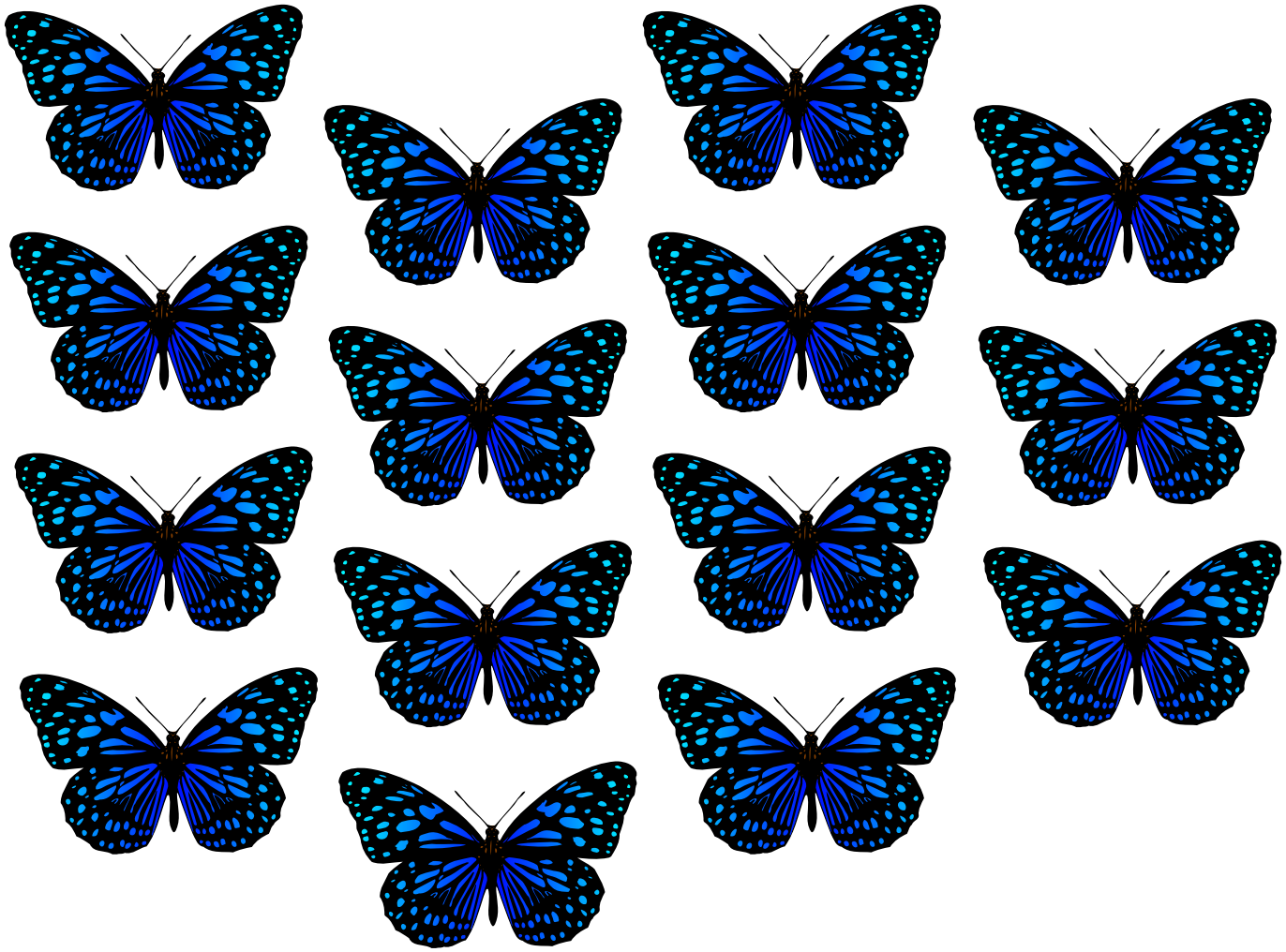

Count the image below & trace the right box

13	17	15

https://www.etsy.com/ca/shop/BAYGDigitals

How Many You Can Count?

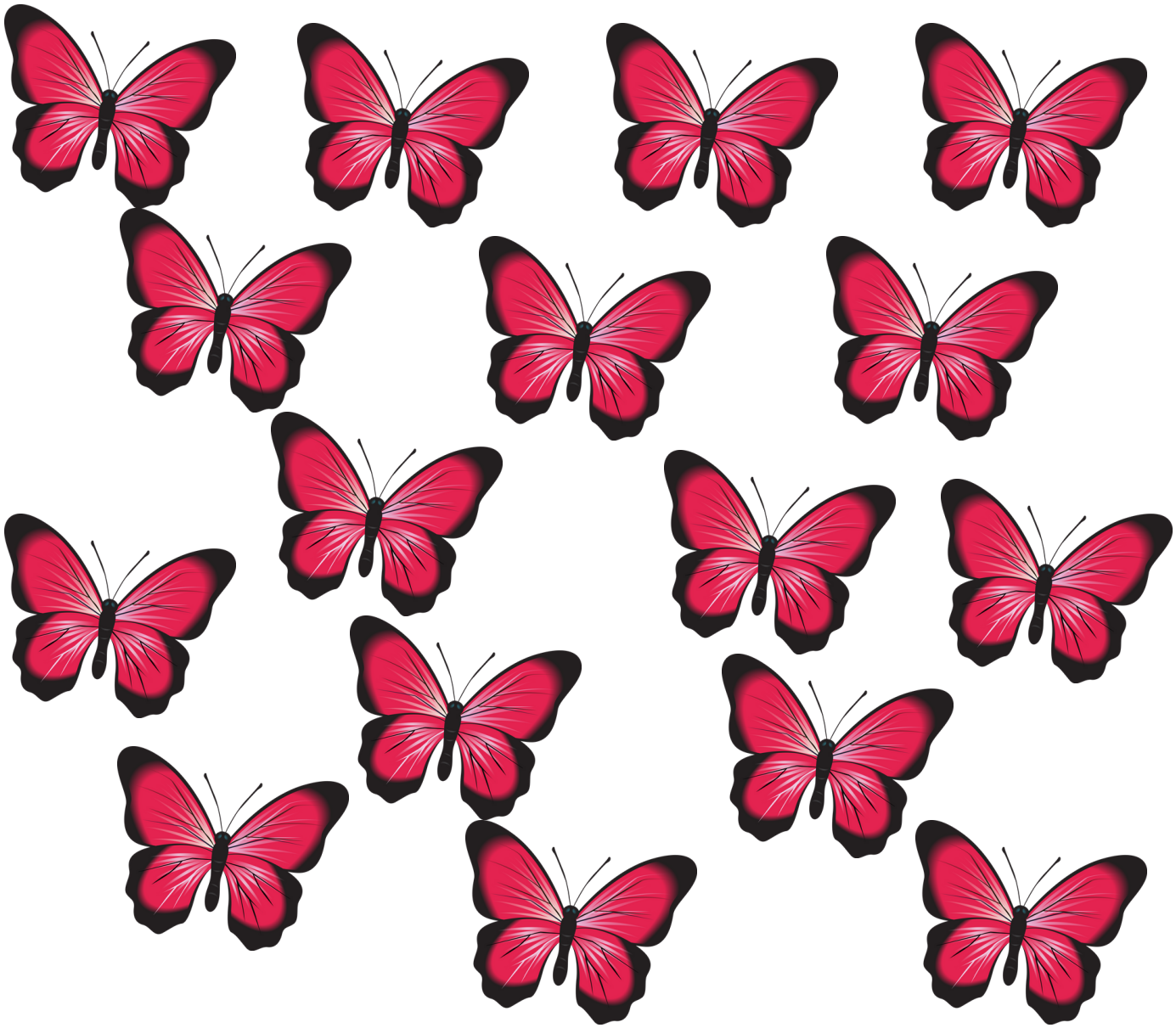

Count the image below & trace the right box

16	19	18

https://www.etsy.com/ca/shop/BAYGDigitals

How Many You Can Count?

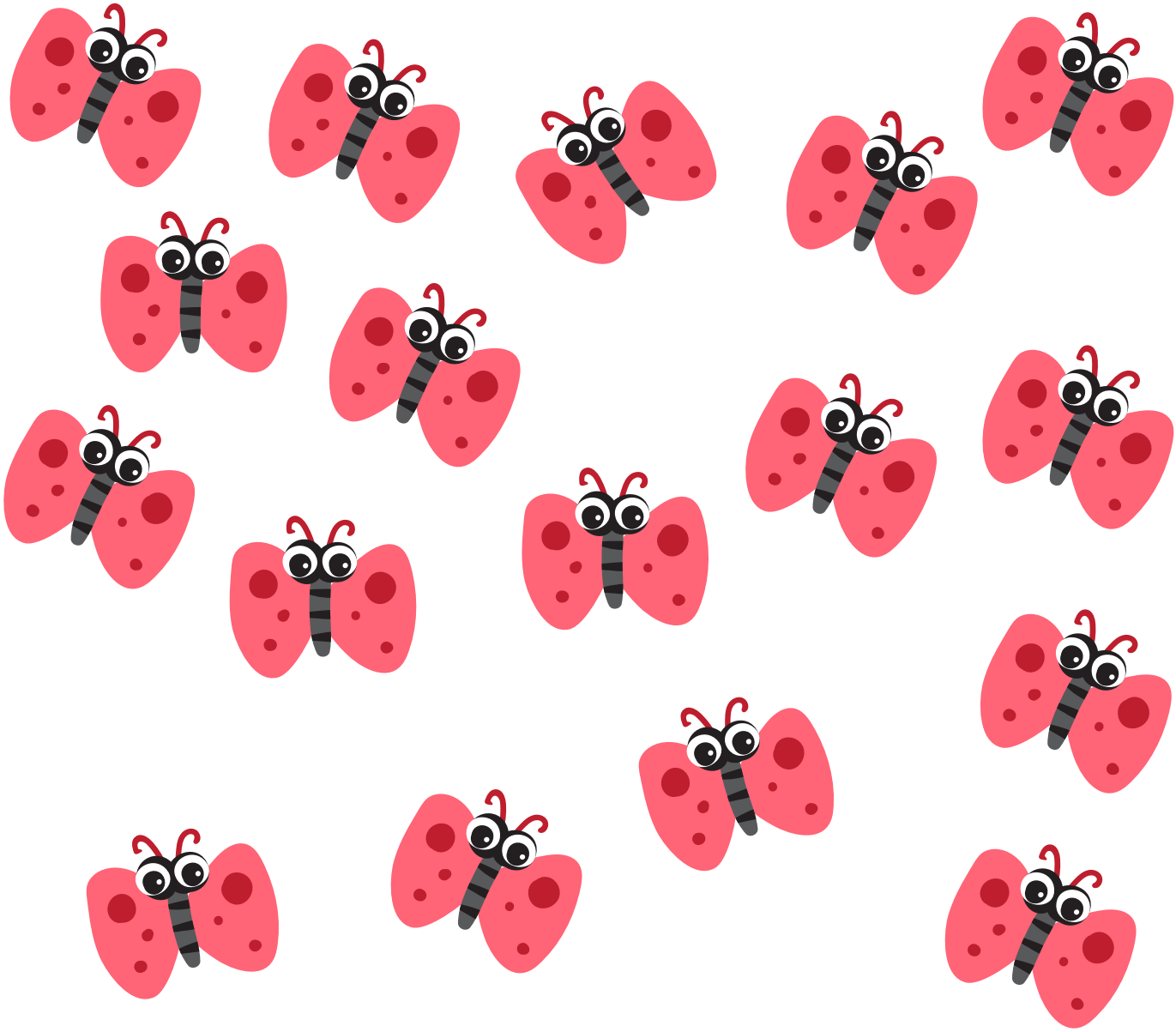

Count the image below & trace the right box

18	16	17

https://www.etsy.com/ca/shop/BAYGDigitals

How Many You Can Count?

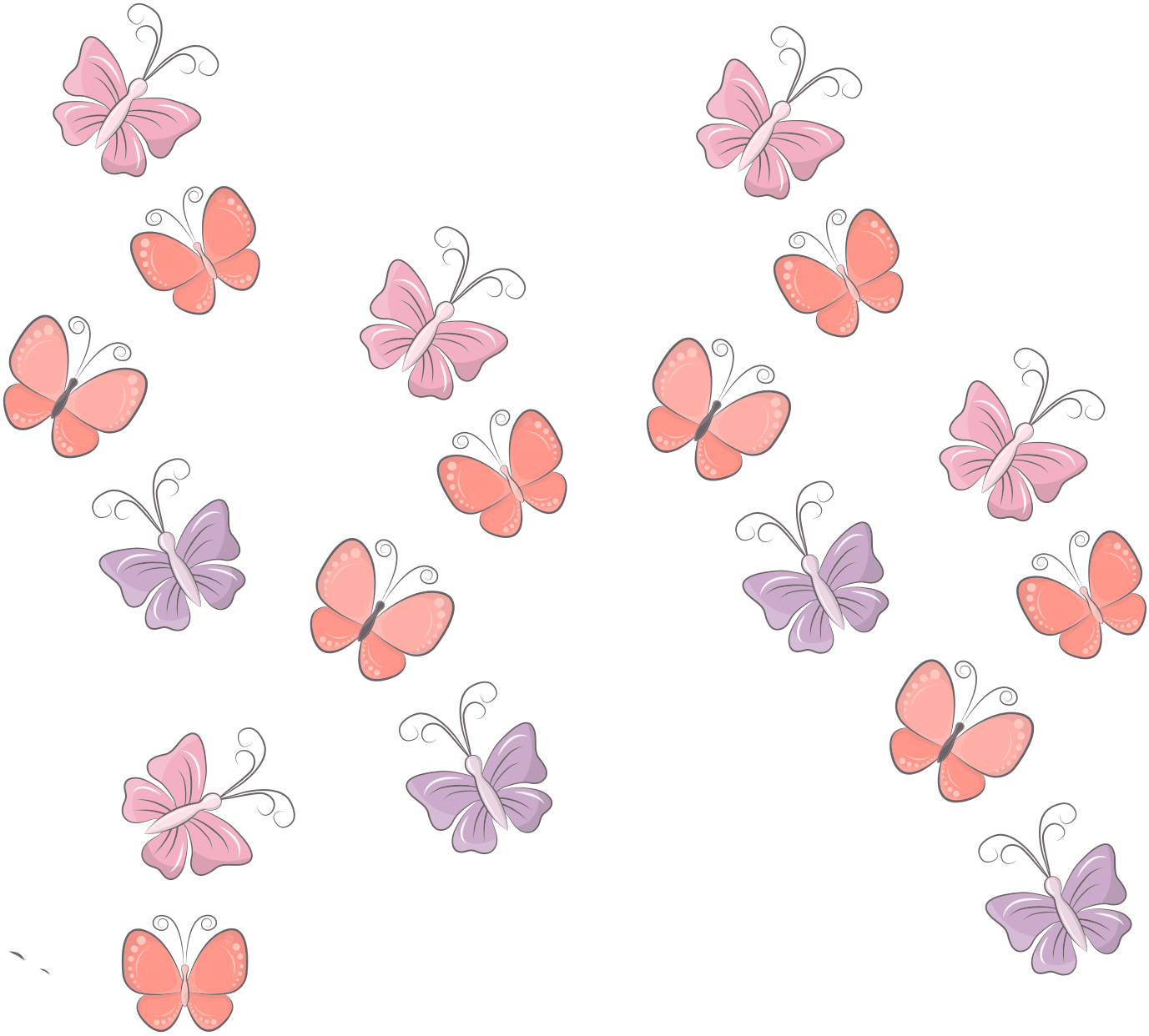

Count the image below & trace the right box

10	18	17

https://www.etsy.com/ca/shop/BAYGDigitals

How Many You Can Count?

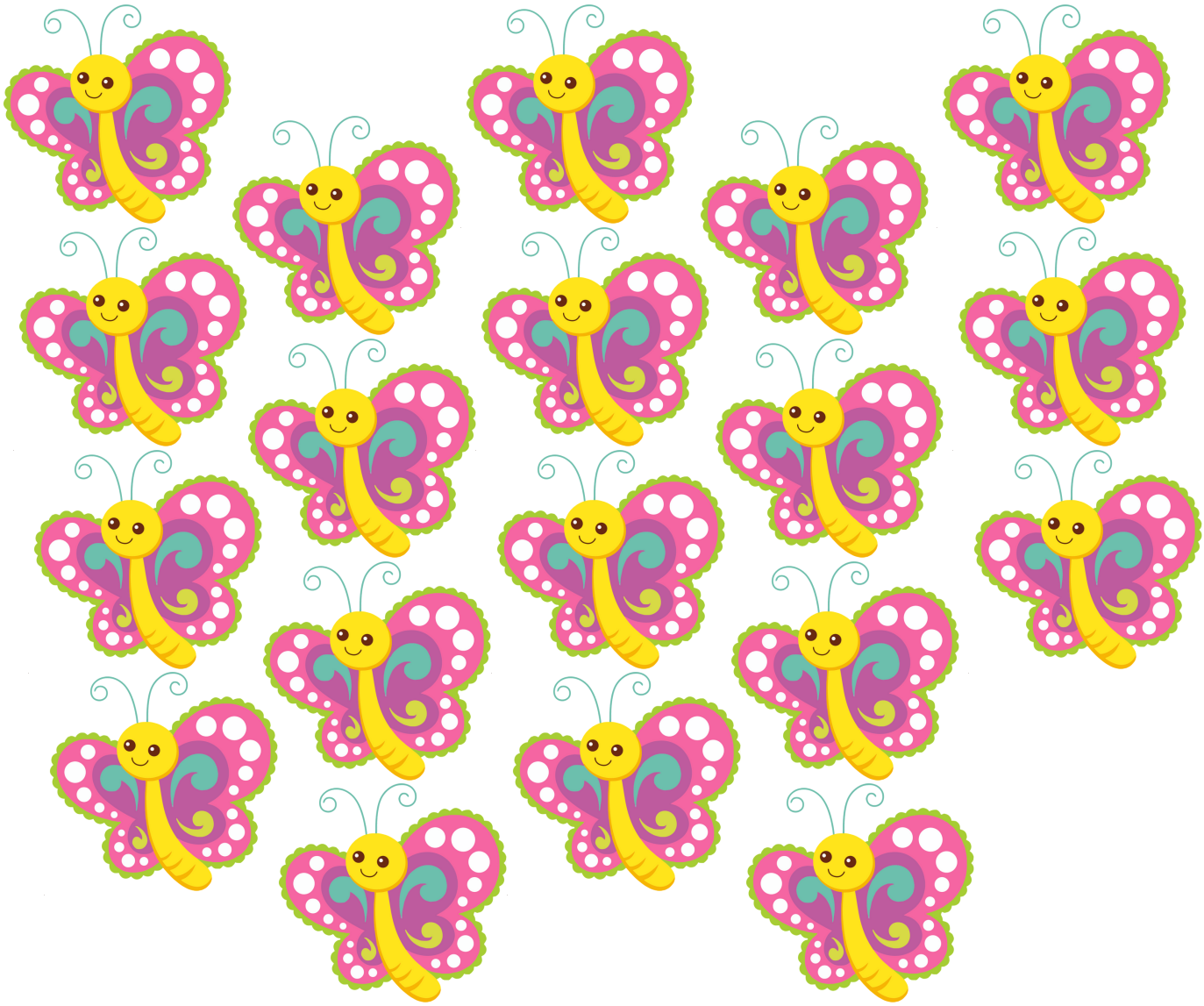

Count the image below & trace the right box

18	10	19

https://www.etsy.com/ca/shop/BAYGDigitals

How Many You Can Count?

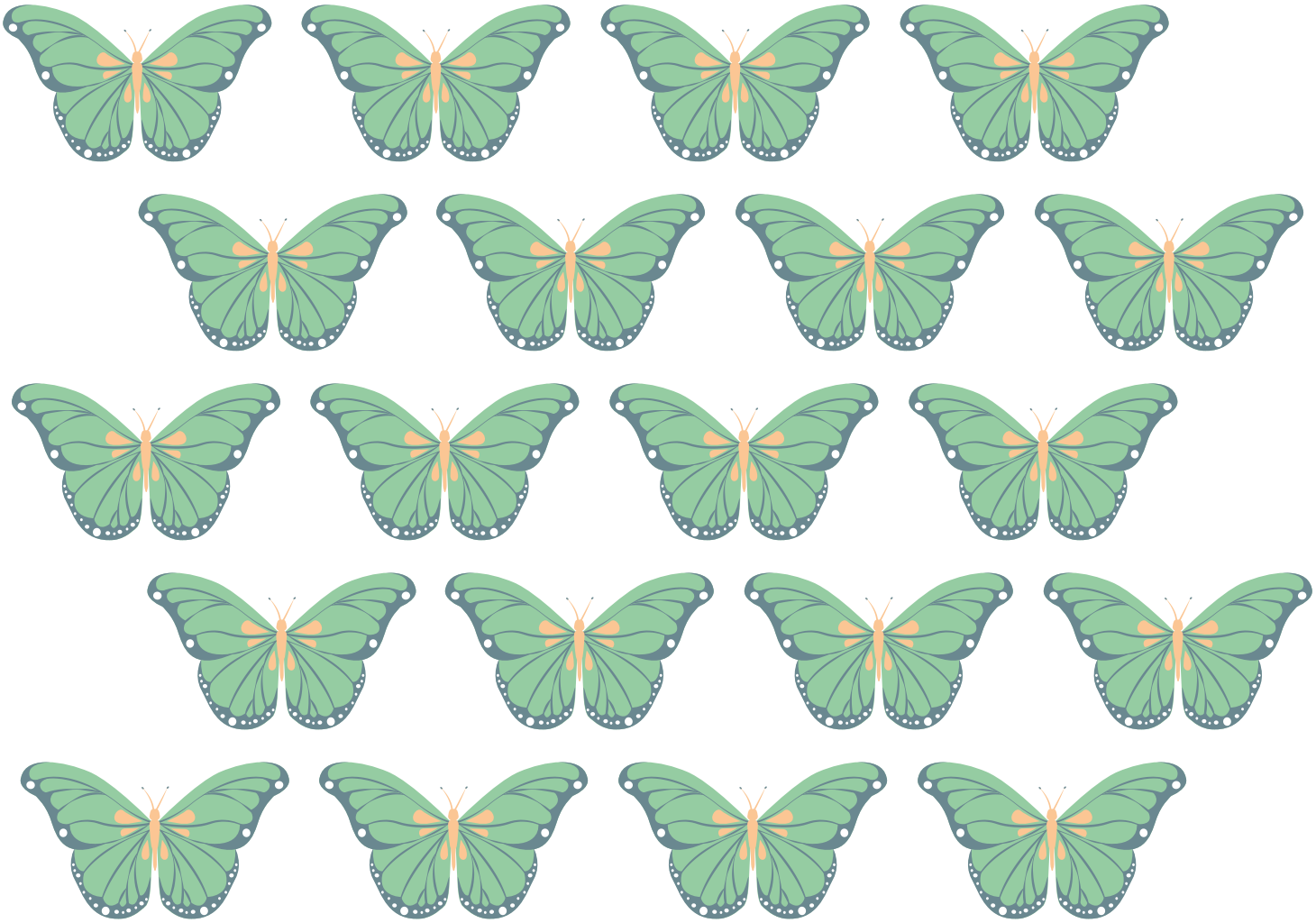

Count the image below & trace the right box

20	19	17

https://www.etsy.com/ca/shop/BAYGDigitals